Nightingale's Diagram

NAME: .....

CLASS: .....

DATE: .....

Basic

1)

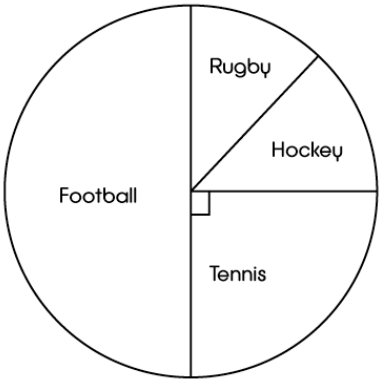

120 people were asked what their favourite sport was. The results were recorded in the pie chart below.

a) Which sport did most people say was their favourite?

b) Which sport did least people say was their favourite?

c) How many people said that tennis was their favourite sport?

d) How many people said that rugby was their favourite sport?

2) Complete the table below to show how you spend an average school day (24 hours). You need to show a minimum of five activities.

Activity	Hour(s) Spent on Activity	Percentage of Day	Degree of Circle

Draw a pie chart to represent this information.

Nightingale's Diagram

NAME: .....

CLASS: .....

DATE: .....

Core

1) Complete the table below to show how you spend an average school day (24 hours). You need to show a minimum of five activities. Draw a pie chart to represent this information.

Activity	Hour(s) Spent on Activity	Fraction of Day	Degree of Circle

2)

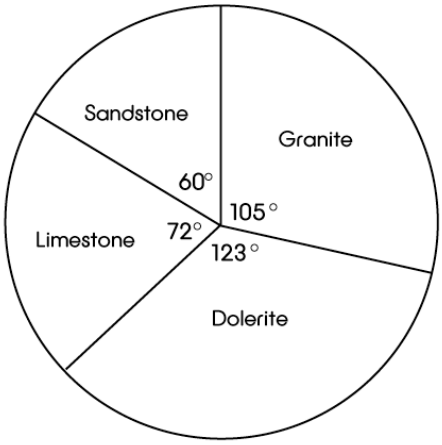

A geologist surveyed a sample of 500 pebbles from a beach and recorded the different types of stone found. The results are recorded in the pie chart below.

How many of the pebbles were:

a) Limestone

b) Sandstone

c) Granite

d) Dolerite

Nightingale's Diagram

NAME: .....

CLASS: .....

DATE: .....

Advanced

2)

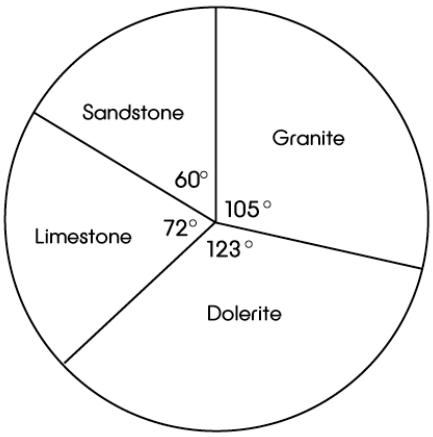

A geologist surveyed a sample of 500 pebbles from a beach and recorded the different types of stone found. The results are recorded in the pie chart below.

How many of the pebbles were:

a) Limestone

b) Sandstone

c) Granite

d) Dolerite

2)

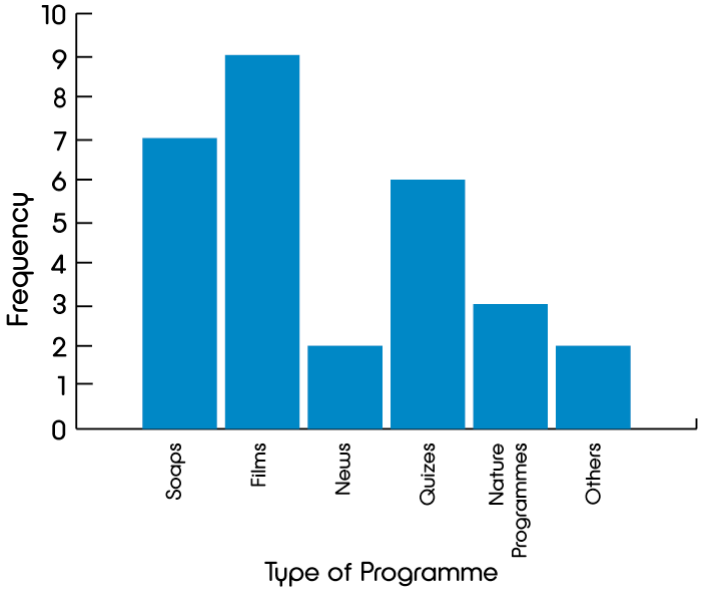

A survey was completed on favourite types of television programme. The results are recorded in the diagram below. Record the same results in a pie chart.

Nightingale's Diagram

ANSWERS

Basic

1) a) Football b) Rugby & Hockey c) 30 d) 15

Core

2) a) 100 b) 83 c) 146 d) 171

Advanced

1) a) 100 b) 83 c) 146 d) 171

2)

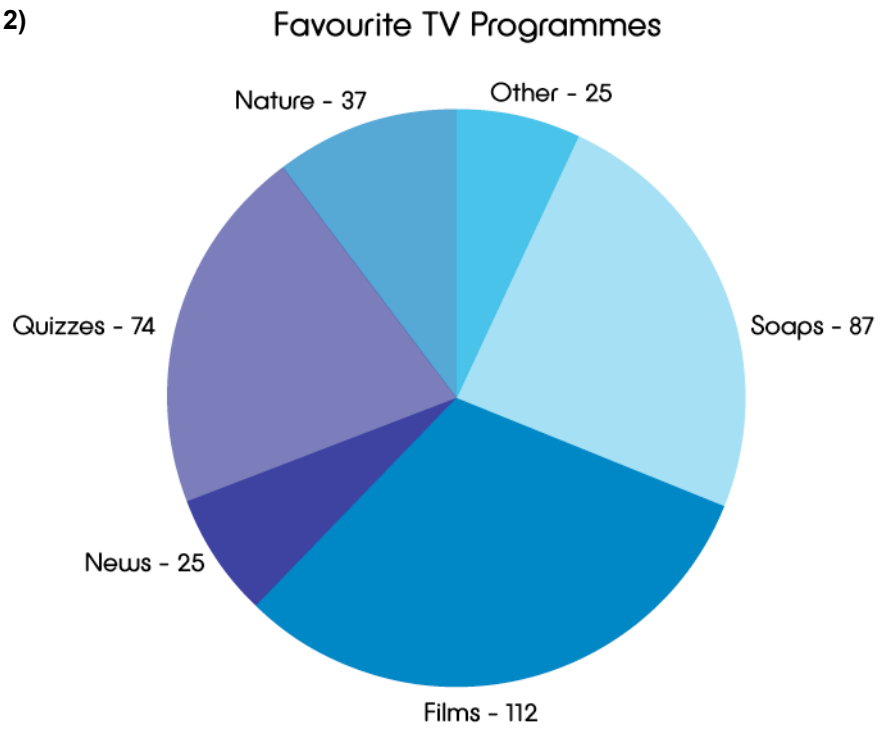