Degrees of Separation: Erdős

NAME: .....

CLASS: .....

DATE: .....

Basic/Core/Advanced

1)

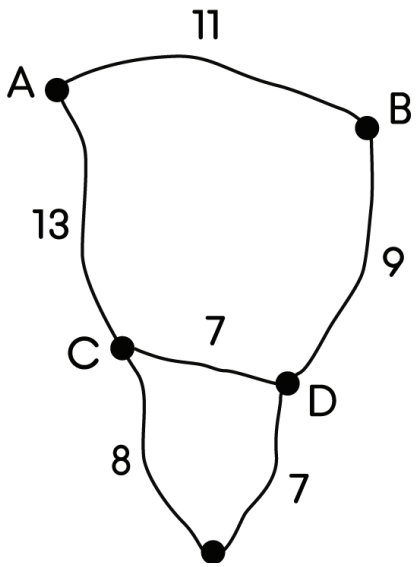

The network diagram below shows the distance, in miles, between some towns.

Copy and complete the mileage chart to show the shortest distances between the towns.

	A	B	C	D	E
A					
B					
C					
D					
E					

2)

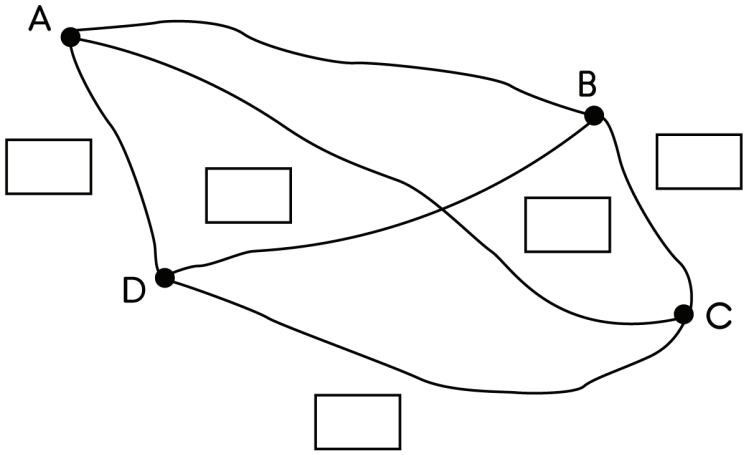

The chart shows the distances between four towns joined by six roads. Fill in the missing distances from the mileage chart in the map.

	A	B	C	D
A				
B	22			
C	35	14		
D	18	26	20	

Degrees of Separation: Erdős

ANSWERS

Basic/Core/Advanced

1)

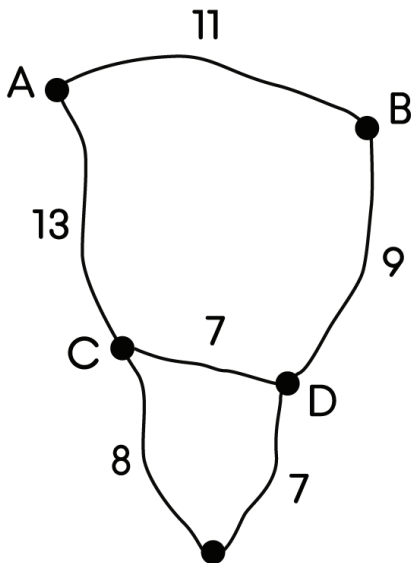

	A	B	C	D	E
A	11				
B	13	16			
C	20	9	7		
D	21	16	8	7	

2)

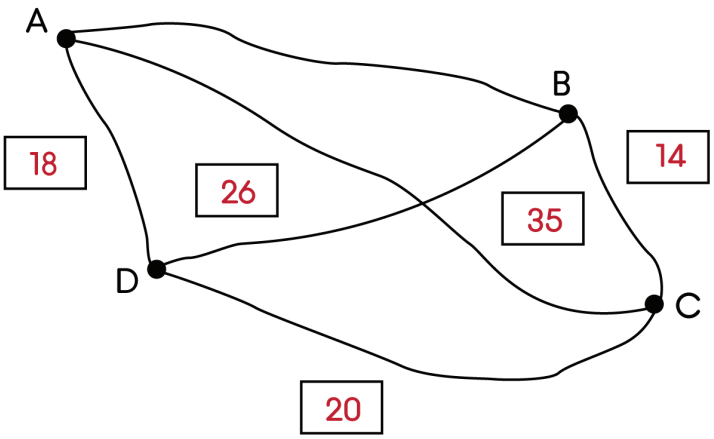

	A	B	C	D
A	22			
B	35	14		
C	18	26	20	