Building the Pyramids

NAME: .....

CLASS: .....

DATE: .....

Basic

1) Name the triangle according to its sides: equilateral, isosceles, scalene or right-angled.

a)

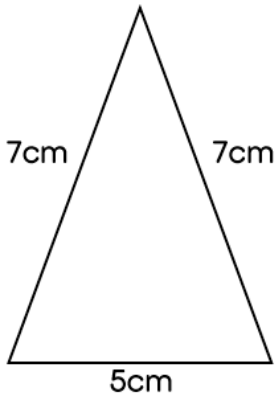

b)

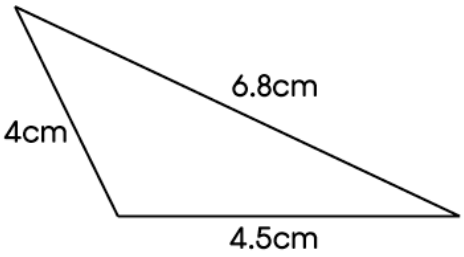

c)

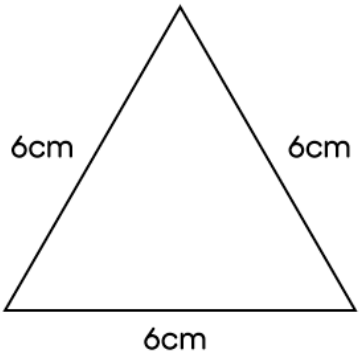

d)

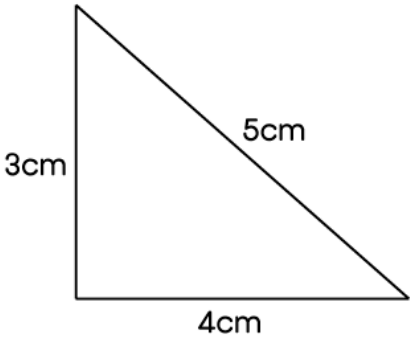

Building the Pyramids

Basic

2) Name the triangle according to its angles: equilateral, isosceles, scalene or right-angled.

a)

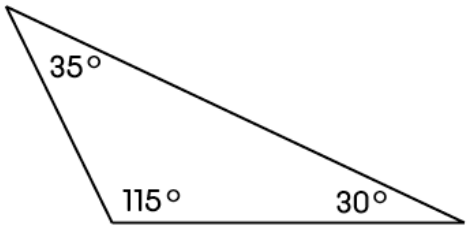

b)

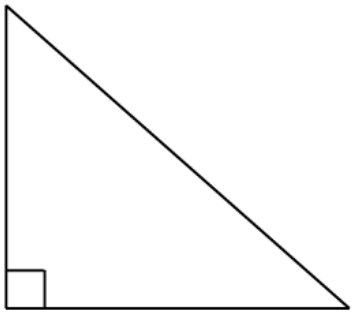

c)

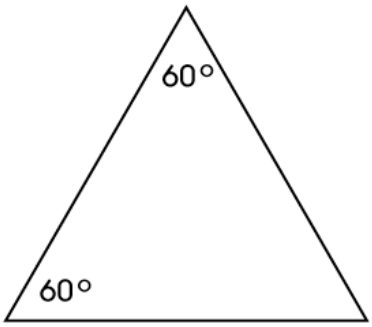

d)

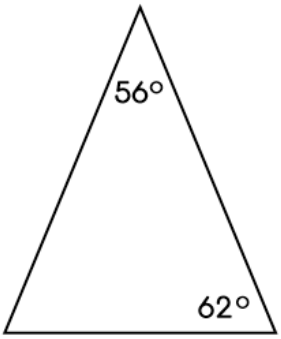

Building the Pyramids

NAME: .....

CLASS: .....

DATE: .....

Core

1) Name the triangle according to its angles: equilateral, isosceles, scalene or right-angled.

a)

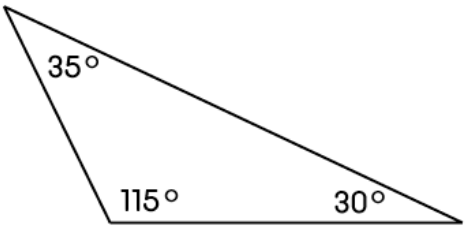

b)

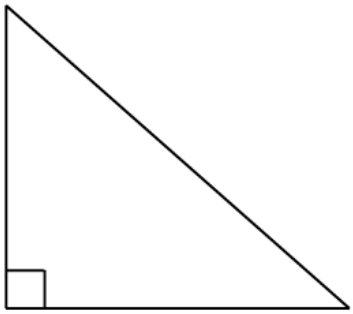

c)

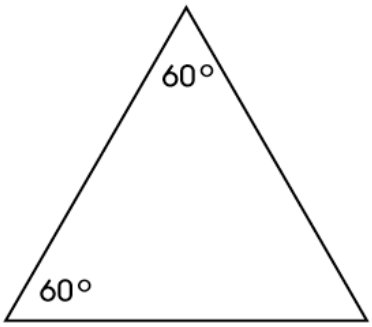

d)

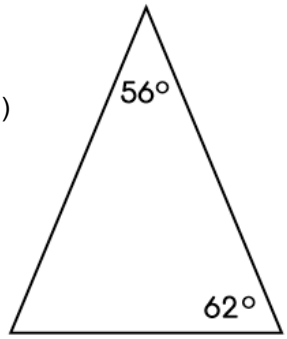

Building the Pyramids

Core

2) Draw the following sketches of triangles accurately:

a)

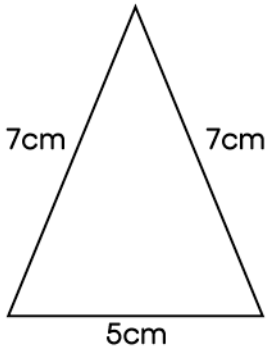

b)

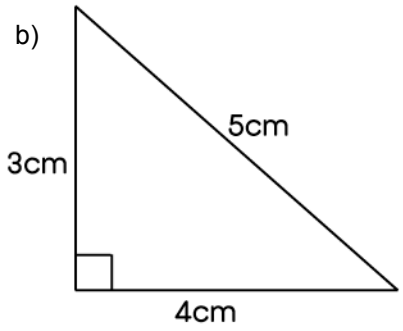

c)

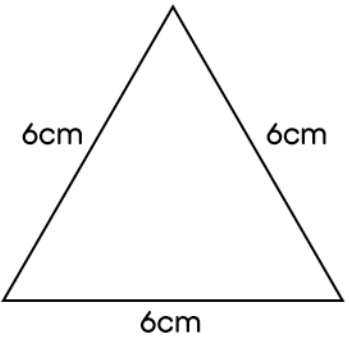

d)

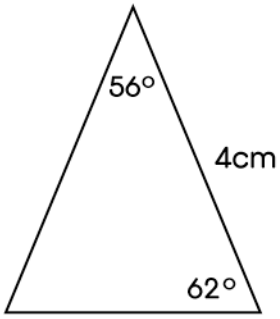

Building the Pyramids

NAME: .....

CLASS: .....

DATE: .....

Advanced

1) Draw the following sketches of triangles accurately:

a)

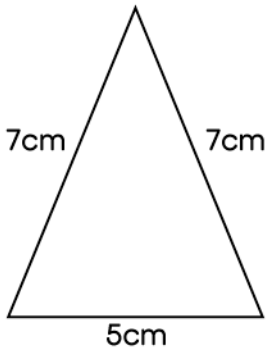

b)

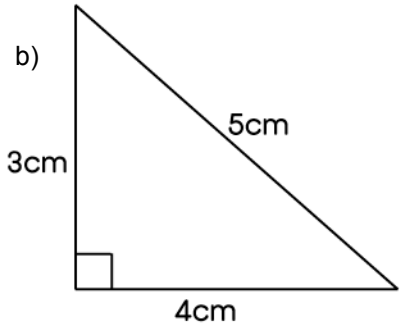

c)

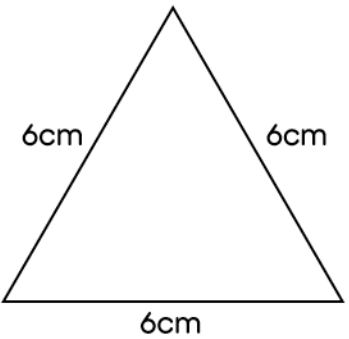

d)

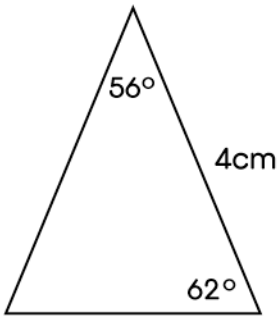

Building the Pyramids

Advanced

2) Calculate the missing side in each of the following right-angled triangles. Give your answers correct to one decimal place.

a)

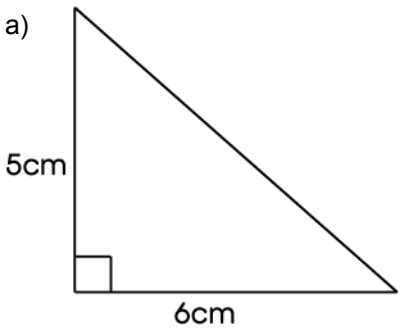

b)

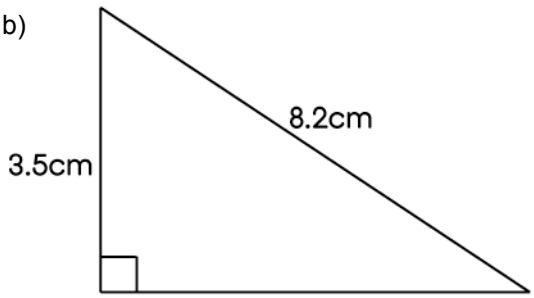

3) Calculate the missing side in each of the following right-angled triangles. Give exact answers.

a)

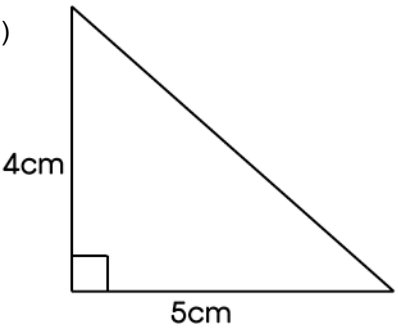

b)

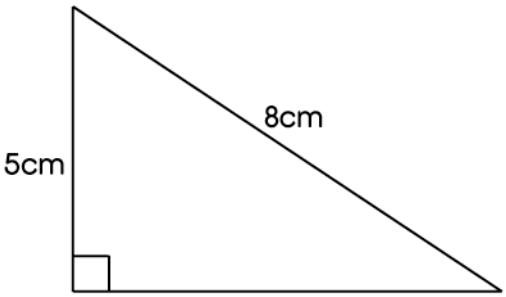

Building the Pyramids

ANSWERS

Basic

1) a) Isosceles b) Scalene c) Equilateral d) Right-angled

2) a) Scalene b) Right-angled c) Equilateral d) Isosceles

Core

1) a) Scalene b) Right-angled c) Equilateral d) Isosceles

Advanced

2) a) 7.8cm b) 7.4cm

3) a) $\sqrt{41}$cm b) $\sqrt{39}$cm